TOPLAMA İŞLEMİ VERİLMEYEN SAYIYI BULMA 1

İskender07

- Aşağıda verilen örneği incelerek verilmeyen toplananı kutucuğa yazınız.

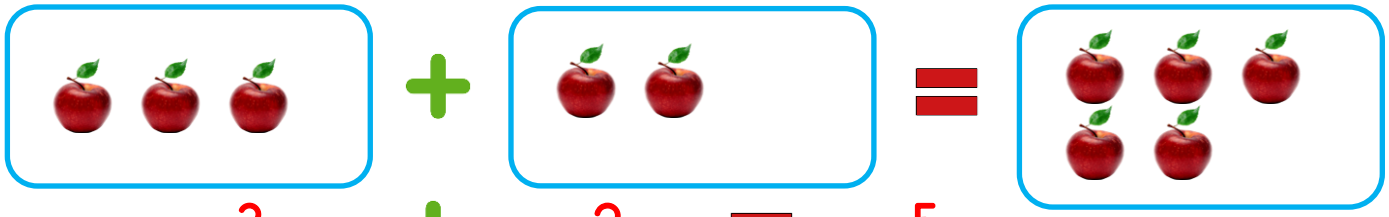

.....3..... + ...2..... = ...5.....

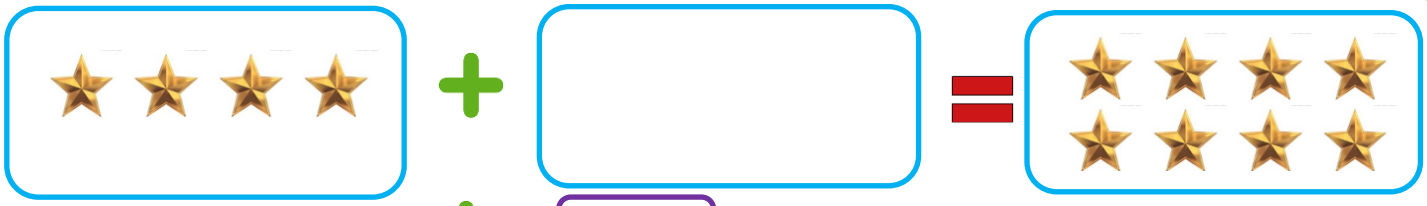

4 + ? = 8

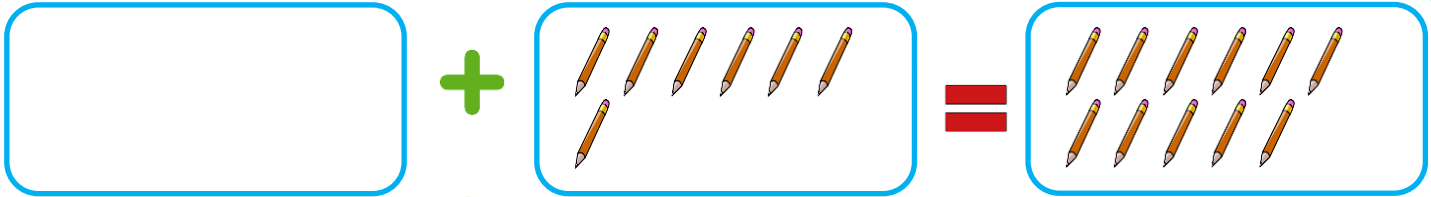

? + 7 = 11

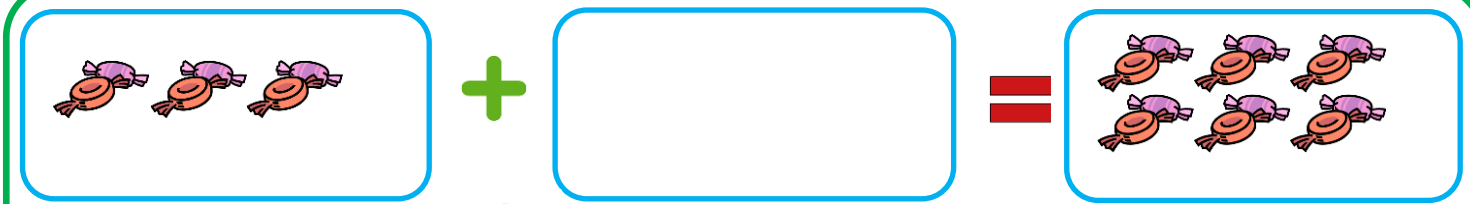

6 + ? = 12

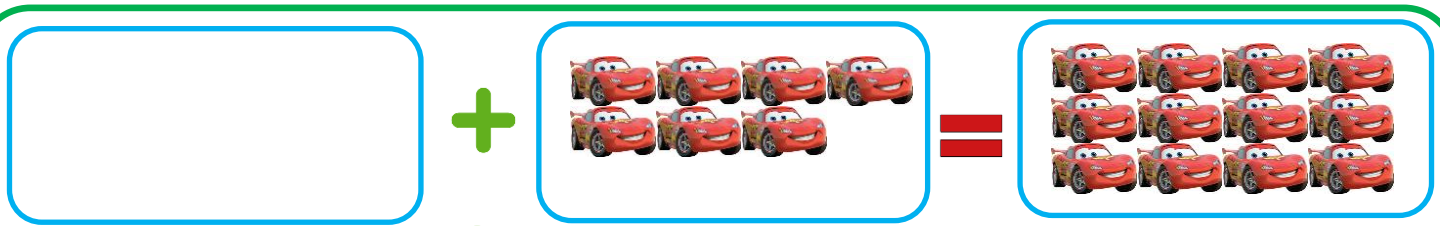

? + 7 = 12

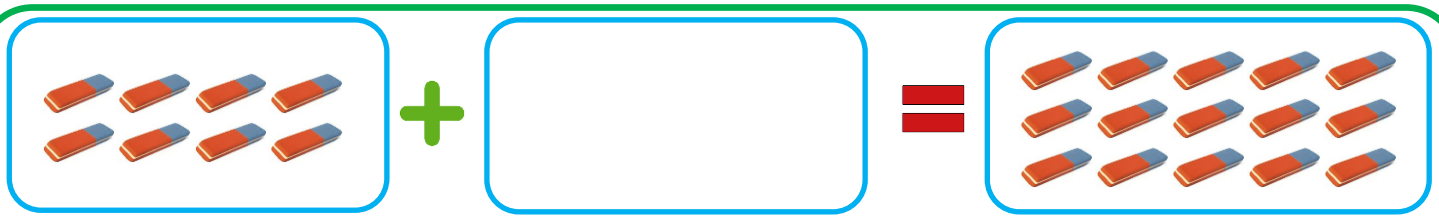

8 + ? = 15

İskender07 (İlkokul etkinlikleri)