KAÇ KİLOGRAM ?

Aşağıdaki ürünlerin kaç kilogram olduklarını altına yazınız.

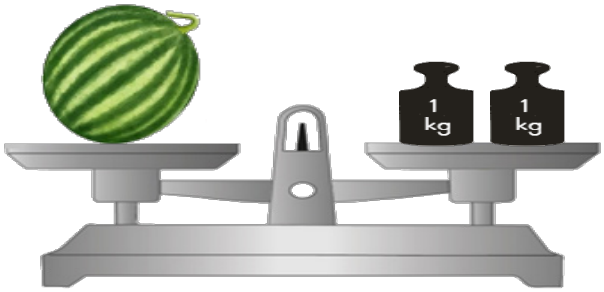

Karpuz ..... kilogramdır.

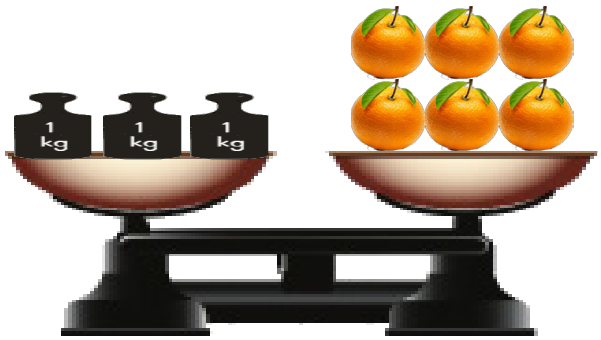

Portakal ..... kilogramdır.

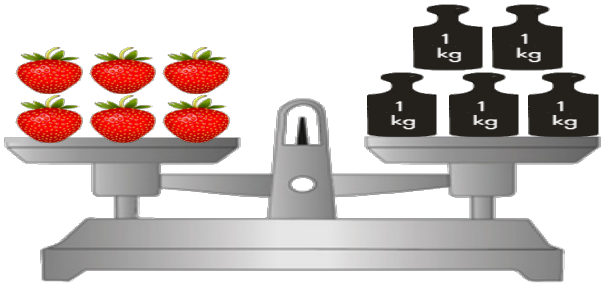

Çilek ..... kilogramdır.

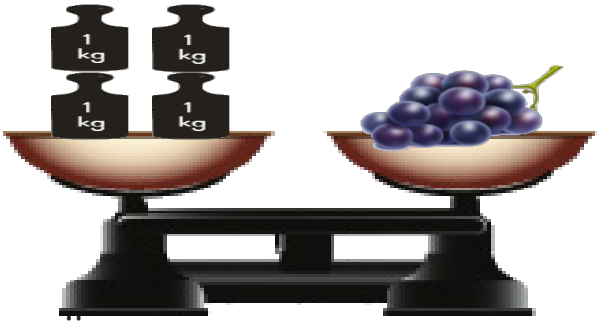

Üzüm ..... kilogramdır.

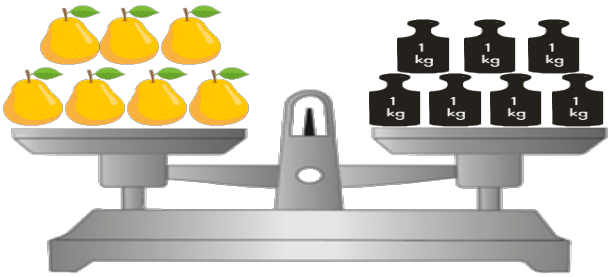

Armut ..... kilogramdır.

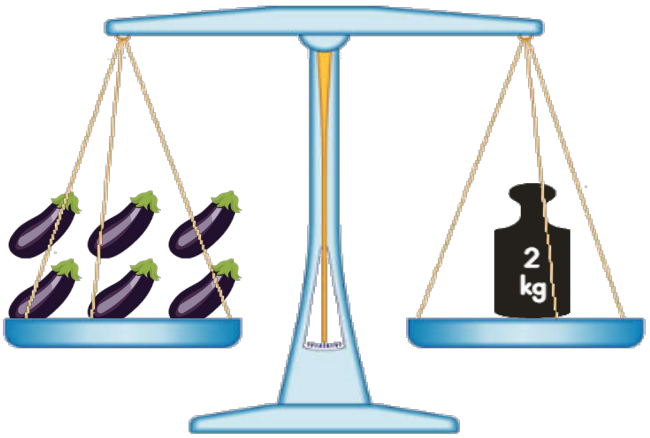

Patlıcan ..... kilogramdır.

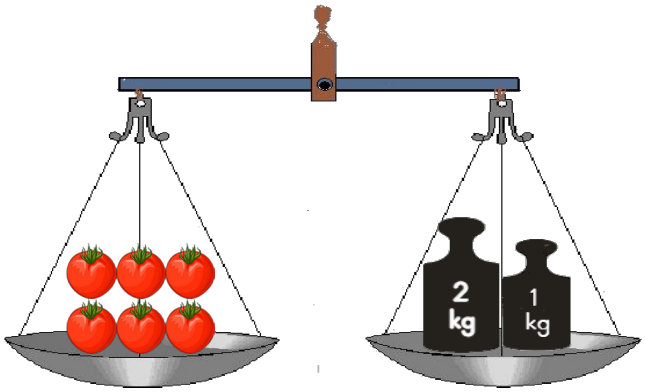

Domates ..... kilogramdır.

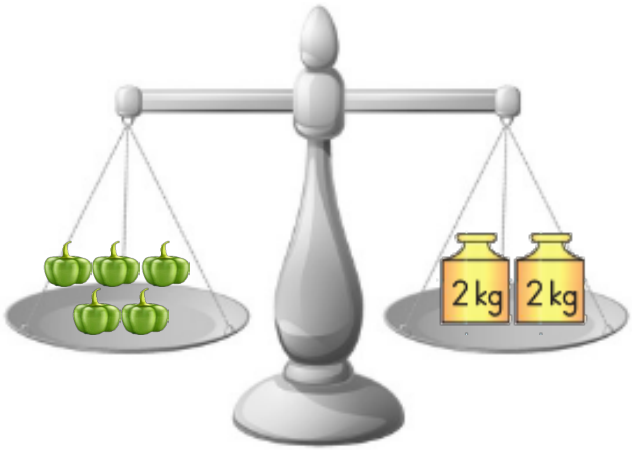

Dolma biber ..... kilogramdır.

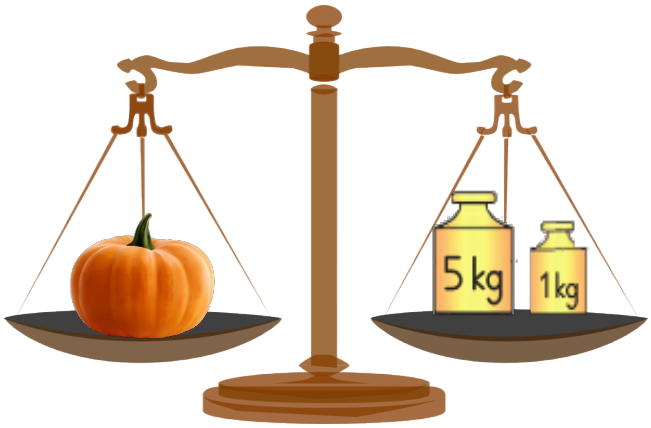

Kabak ..... kilogramdır.